Name : ..... Class : .....

Multiplication

Write an expression for the following illustrations

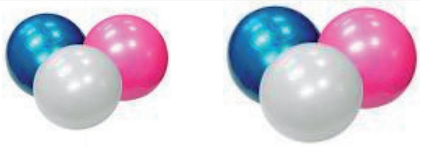	=
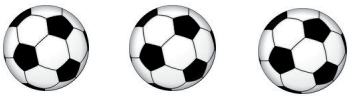	=
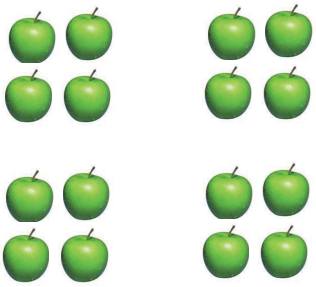	=
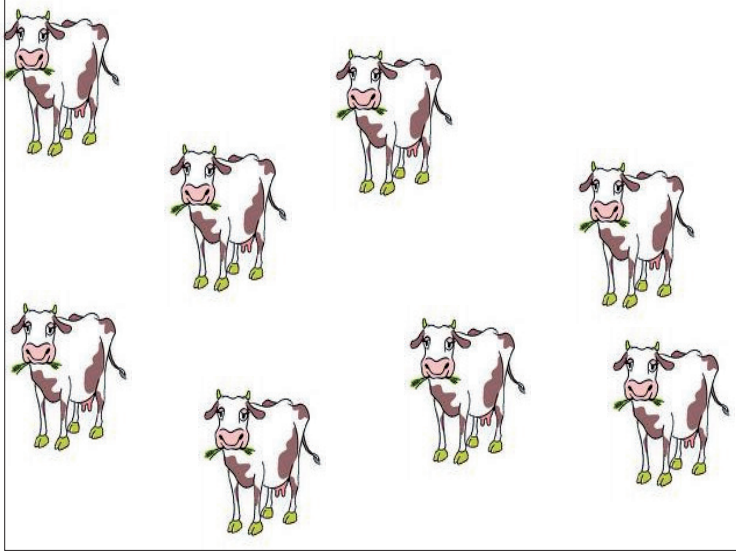	=

Answers

Write an expression for the following illustrations

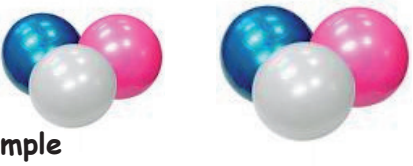 Example	= 3 x 2
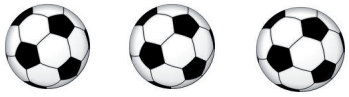	= 1 x 3
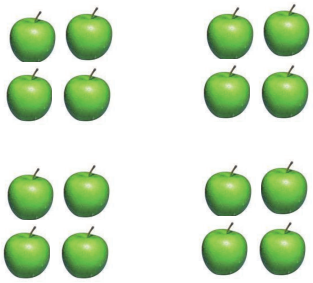	= 4 x 4
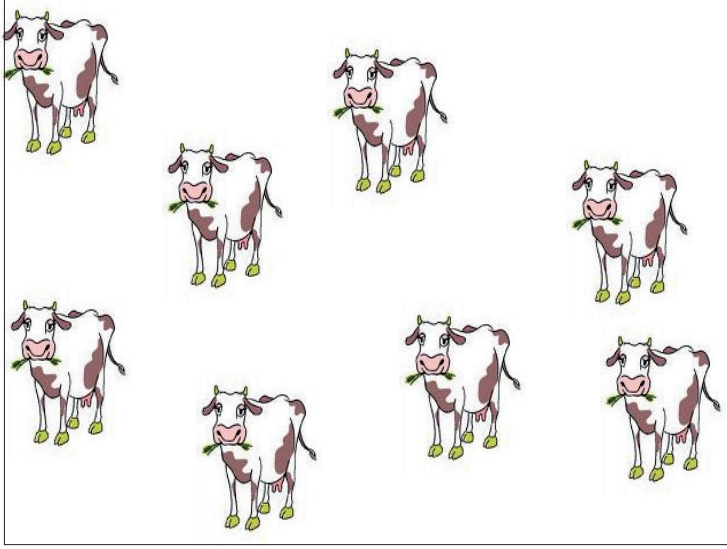	= 1 x 8