Name: Class:

Time

Show the time for each clock.

1. 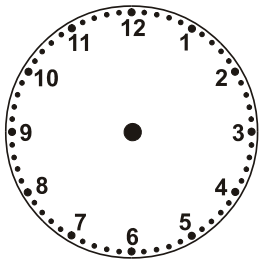

12:30

2. 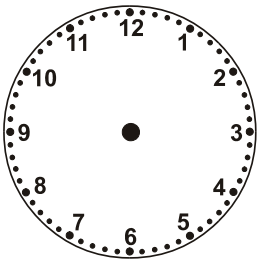

5:00

3. 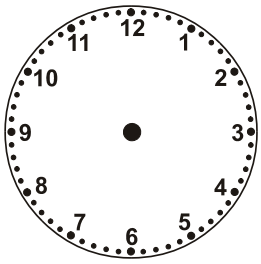

10:30

4. 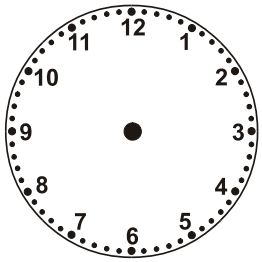

6:30

5. 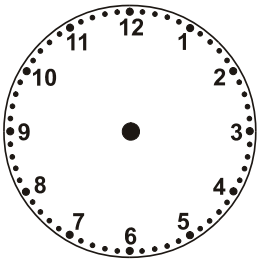

4:00

6. 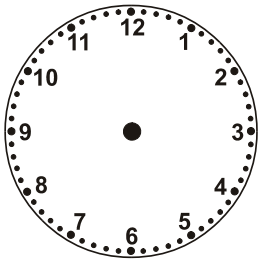

5:30

7. 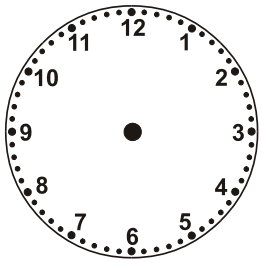

3:30

8. 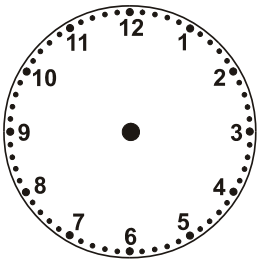

10:00

9. 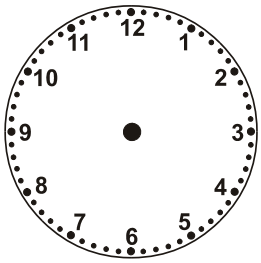

6:00

10. 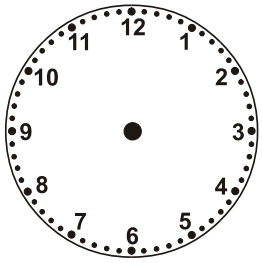

8:00

11. 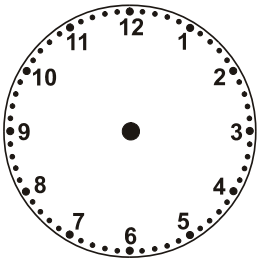

2:00

12. 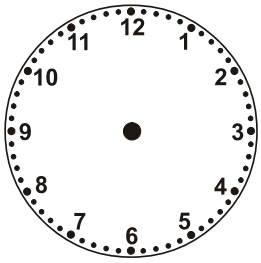

11:30

Class:

Time

Show the time for each clock.

1. 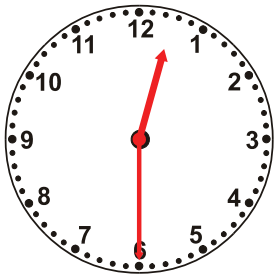

12:30

2. 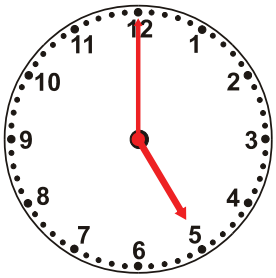

5:00

3. 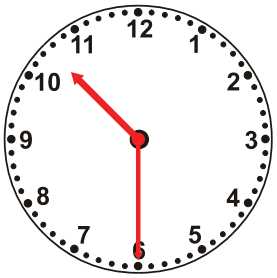

10:30

4. 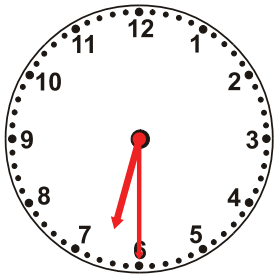

6:30

5. 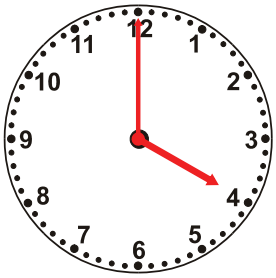

4:00

6. 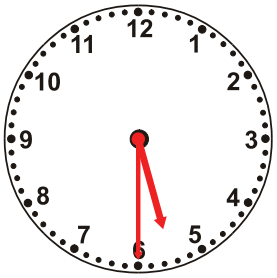

5:30

7. 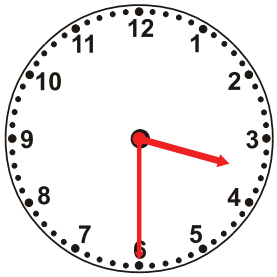

3:30

8. 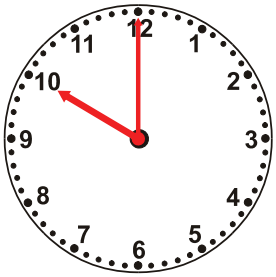

10:00

9. 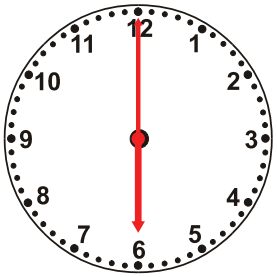

6:00

10. 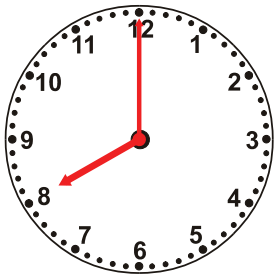

8:00

11. 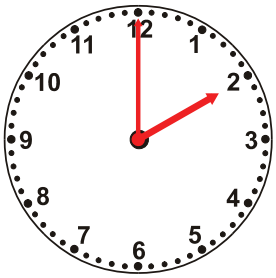

2:00

12. 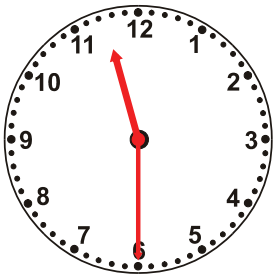

11:30